Name_____

# EDM Unit 10 Study Guide

1.

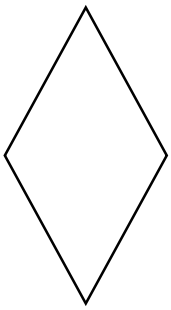

Draw the lines of symmetry.

2. Count by 1's. 3,447, 3,448, _____, _____, _____, _____, _____, _____

3.

4.

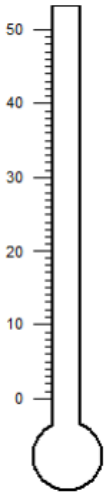

Mark the temperature to show 47 degrees F.

4.

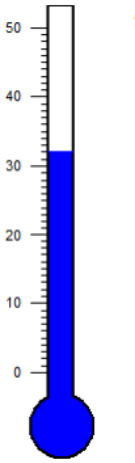

Write the temperature shown on the thermometer.

_____ °F

5. Find the rule and complete the "What's my Rule?" Table.

| in | out |
|---|---|
| 250 | 300 |
| 425 | 475 |
| 400 | |
| | 550 |

| Rule |
|---|
| |

Name_____

# EDM Unit 10 Study Guide

Use coins and bills. Write the amount.

6. 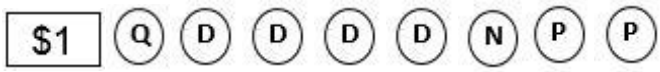

= $ _____

7. 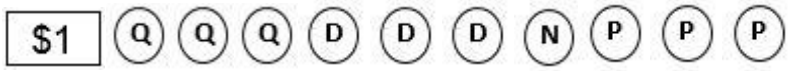

= $ _____

Fill in the blanks. Write *ones, tens, hundreds or thousands*.

8. The 4 in 4,621 stands for 4 _____.
9. The 6 in 3,568 stands for 6 _____.
10. The 3 in 7,394 stands for 3 _____.

11.

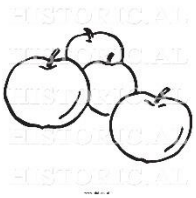

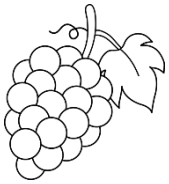

You buy

Apples — 1 lb at $1.78

and

Grapes — 1 bunch at $3.07

a. Estimate the total cost.

Estimated cost: $ ____ + $ ____ = $ ____

b. Use a calculator. Find the exact cost. Write the amount in dollar and cents notation.

Exact Cost: $ _____

12. You buy a bottle of juice for $3.16. You give the cashier $5.00. How much change should you get? Show your work.

13. 4 people share 20 cookies. How many cookies does each person get?

_____

Show your work.